Homework p. 713: 9, 11, 14, 16, 17, 18

Find the volume and surface area to the nearest tenth.

9.

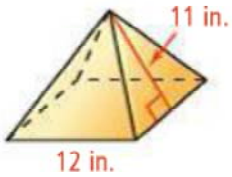

11.

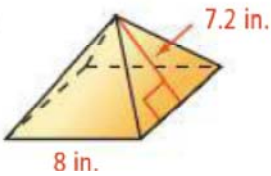

14.

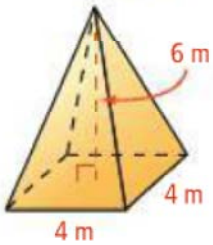

16.

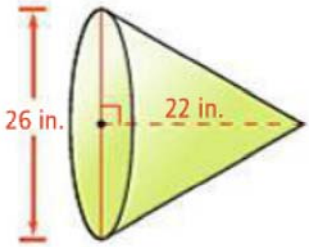

17.

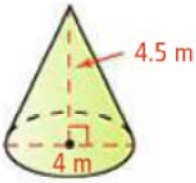

18.

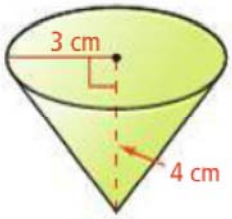